SEE NOTES ON LAST PAGE

SHENANDOAH MOUNTAIN RESCUE GROUP WRITTEN TEST FOR BASIC MEMBERSHIP

JUNE 1983
~~October 1982~~

I. Survival and Wilderness Travel

1. Which of the following is least likely to be a cause of outdoor death in the eastern US?

   a. inadequate wind and rain protection
   b. bad judgement in making the decision to continue a climb or hike instead of turning back in the face of worsening weather
   c. cotton blue jeans
   d. inadequate supplies of survival food

2. Munchies for on the trail should:

   a. have lots of sugar and starch (carbohydrates) to provide quick energy.
   b. have only a little fat to avoid difficulty in digestion.
   c. both a and b are true

3. It is a clear, still night and you must bivouac out with just your daypack. All other things being equal, will you sleep warmer out in the open field or under the edge of the trees?

   a. You'll be warmer in the open away from the cooling effect of evaporation from the trees.
   b. You'll be warmer with the trees above you to block radiation heat loss.
   c. It doesn't make make a bit of difference.

4. Alcohol taken orally causes vasodilation (increased blood flow) to the skin, causing a feeling of a warm flush, but thereby increases heat loss and predisposes to hypothermia.

   a. true
   b. false

5. Lithium and nickel-cadmium dry cell batteries are far superior to carbon-zinc dry cell batteries in their performance in the cold.

   a. true
   b. false

6. As you are driving to a mission, you hear that a cold front is approaching from the west. You go out in the field expecting:

   a. a long period of lowering cloud cover associated with steady rain and then gradual clearing.
   b. sudden storms and heavy winds followed by clearing and possibly some strong winds.
   c. Santa Claus, and maybe a few reindeer.

7. Any bite by a wild mammal (e.g. raccoon) needs to be treated by a doctor because of the danger(s) of:

   a. infection at the wound site.
   b. tetanus.
   c. rabies.
   d. all of the above are true

8. The major treatment for vomiting and diarrhea in the field (better in the field than in the tent) is fluid replacement.

   a. true
   b. false

9. Rapid rewarming of a person who has been hypothermic for a long period may cause sudden death of the person.

   a. true
   b. false
   c. true, but very rarely

10. You are out with some of your friends on a late fall hike and you notice that one of your friends is withdrawing from the conversation, lagging behind, and has dropped his water bottle without knowing it. Although he isn't shivering when your group stops for a rest, you suspect that all the partying he did the night before the hike might have made him a little susceptible to hypothermia, so you:

    a. put some extra warm dry clothes on him.
    b. cajole him into eating some candy for energy.
    c. persuade him to drink some water or Gatorade because he might be a bit dehydrated which also predisposes to hypothermia.
    d. slow down the pace and pick a closer campsite than planned.
    e. you should do all of the above

11. Heat exhaustion is characterized by pale skin, rapid pulse, and sometimes nausea. It is a more-or-less normal response to overexertion in a hot environment, and can be cured by elevating the feet, rest in the shade, and Gatorade or a similar fluid to drink, in the vast majority of cases.

    a. true
    b. false

12. The extreme pain of blood under pressure under a fingernail after a crush injury (=a subungual hematoma) may be greatly relieved (and should be) by drilling or burning a hole through the fingernail to let the blood out.

    a. true
    b. false

13. Minor wounds in the field may be adequately treated on a temporary basis by applying iodine tincture or merthiolate into and around the wound and applying a sterile dressing.

    a. true
    b. false

14. Proper treatment for a badly sprained ankle in the field include

    a. elevation.
    b. ice or cold packs for 24 hours (but avoiding frostbite).
    c. an elastic bandage around the ankle (taking care to not impair circulation.
    d. aspirin to reduce pain and swelling.
    e. all of the above are appropriate

II. Land Navigation

1-10: Identify and describe the features circled on Figure 1:

Question	Grid Coordinates	Feature (Be Specific)
1.	CØ8Ø4	_____
2.	CØØ28	_____
3. (WATER FEATURE)	C35Ø7	_____
4. (WATER FEATURE)	C4ØØ7	_____
5. (ALSO AT CØ158	CØ251	_____
6. (RED DASHED LINE)	CØ348	_____
7.	CØ54Ø	_____
8. (MARKS IN RIVER)	CØ847	_____
9.	C3912	_____
10.	C2Ø35	_____

For questions 11-15, refer to Figure 2, which is a reduction of a 7.5 minute series 1:24000 topographic map with just the black and blue overprint, and Figure 3, which is a portion of a Virginia Aeronautical Chart.

11. What is the magnitude and direction of the magnetic declination on Figure 2 (as of 1972)?

12. What is the next 7.5 minute quad SE of the one shown in Fig. 2?

13. You are at South River Picnic Area (bottom right of Fig. 2). What is your latitude and longitude, to the nearest minute?

    Latitude

    Longitude

14. What UMS grid is South River Picnic Area found in?

15. What is the magnetic bearing off the Montebello VOR to the South River Picnic Area? (TO THE NEAREST 5 DEGREES)

    Off the Gordonsville VOR? (TO THE NEAREST 5 DEGREES)

16. It's lunchtime. You're facing into the sun, which means you're basically

    facing _____ (compass direction) and your shadow points:

17. You are at ~~(1523)~~ C1423 on Figure 1, and you receive a message to proceed to C1707 to meet with Team Foxtrot which just made a find. Plot on the map a good route to ensure you find Team Foxtrot with as little difficulty as possible. If you use any of the following, mark the corresponding letters on the map next to where you used it.

    A. Coarse Orienteering
    B. Fine Orienteering
    C. Catching Features
    D. Aiming Off
    E. ATTACK POINT(S)

18. You are standing at Edinburg Gap (Fig. 1). What is the true bearing to the stream intersection at C2714? The magnetic bearing?

    True Bearing:

    Magnetic Bearing

19. You find yourself somewhere along the ridge of Powell Mtn. You can see the gravel pit outside Edinburg at about 290° magnetic. What is your approximate location in ASRC grid coordinates?

III. Search

1-6: fill in the name of the position; do not use abbreviations.

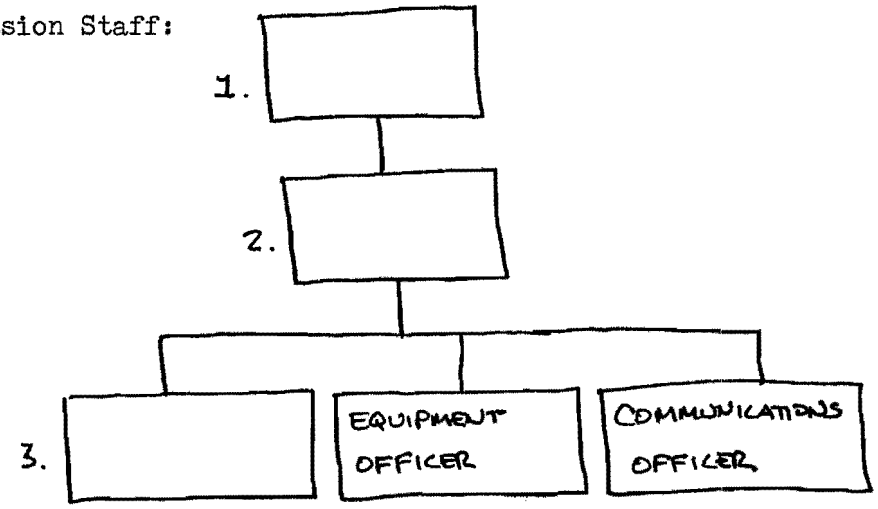

ASRC Mission Staff:

ASRC Quick Response Team:

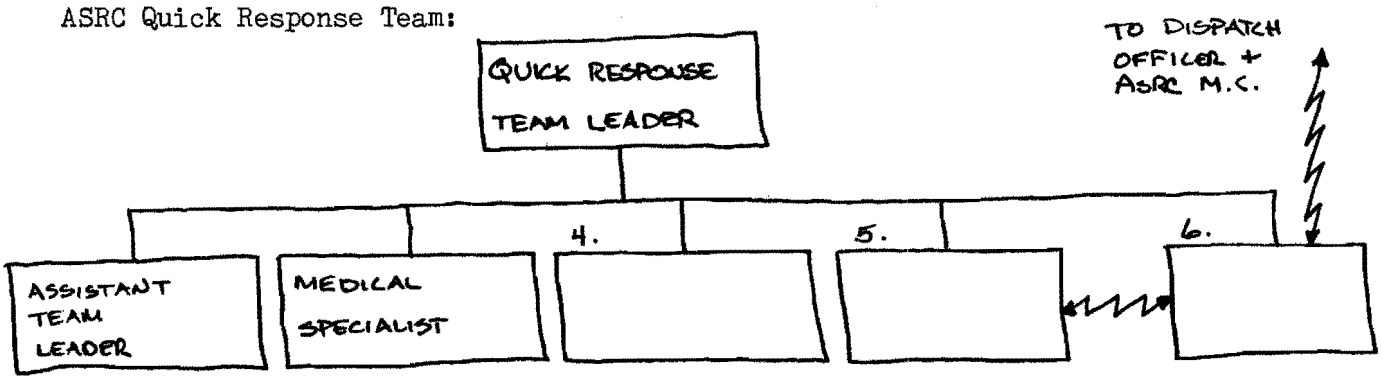

JAGGED LINES ARE COMMUNICATIONS LINKS.

7. _____ flag(s) are used to mark temporary line search boundaries,

   and _____ flag(s) are used to mark clues.

8. To help preserve night vision, one may place a _____ (color) filter over one's headlight.

9. Most enlightened searchers would agree that scratch and wide-spaced line searching are more efficient use of searcher-hours than close-spaced for finding a responsive victim. Is wide-spaced line search also more efficient than close-spced in finding clues randomly distributed throughout an area? Efficiency in this case means clues found per searcher-hour of search time, not including transportation or organization time for the teams.

10. The ASRC defines two types of line search, grid and contour. Which is more appropriate for flat terrain, and which for hilly or mountainous terrain?

    Flat:

    Hilly or mountainous:

11. Refer to Figure 2. You are the ASRC MC for a mission where you are assisting the CAP MC by running a night ELT search on a wintry night. You are sitting in Gene's van freezing your _____(s) off, and the following fixes come in over the radio:

Tm. location	True bearing
ALFA: South River Picnic Area	347°
CHARLIE: US 340 1 mile N of US 33 (just N of Elkton)	45°
FOXTROT: Comertown (jct. 602 & 603 near town of Shenandoah)	120°

    If these are accurate, where is the crash site?

12. When may you approach a helicopter which still has its rotors turning?

13. In general, who is in charge of a lost person search within a National Forest in Virginia?

14. The USAF ARRS RCC at Scott AFB has responsibility and authority for for all inland downed aircraft search in the US. True or false?

15. In Virginia, you are protected from (civil, criminal, or both?) CIRCLE ONE prosecution by the Good Samaritan Law if the following two conditions hold:
    1. aid is given in good faith
    2. (FILL IN) _____

16-18: In approximately one sentence, describe or define the following legal concepts:

16. Standard of Care:

17. Abandonment:

18. Implied Consent:

IV. Mountain Rescue

1. Why should one not use a single locking carabiner clipped into a nylon seat sling for a carabiner wrap rappel?

2. Describe the primary uses of "static" and "dynamic" ropes and give a brand name example of each.

3. What advantage, important in mountain rescue work, does a laid rope have over a braided kernmantel rope?

4. What general class of chemicals is most damaging to nylon ropes?

5.

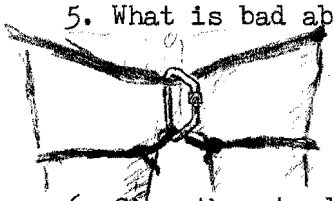

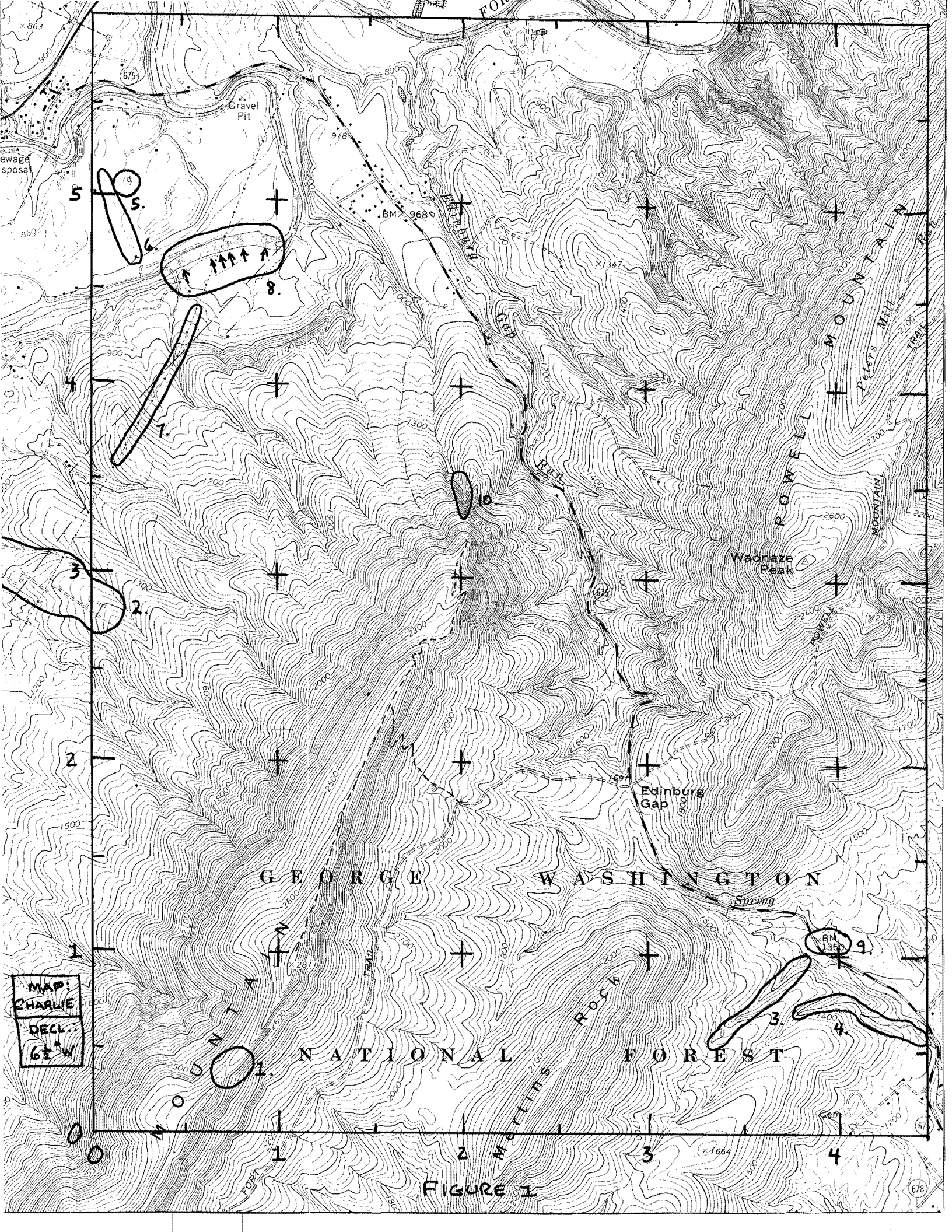

What is bad about the illustrated method of a seat harness tie-in? (WILL NOT BE GRADED)

6. Give the standard ASRC commands for non-technical evacs:

   litter captain wants two more bearers to take over on the litter:

   two new bearers have ahold of litter; front bearers may peel off:

   back litter bearers may peel off and proceed to front of litter in preparation to ladder the litter:

   lift up the litter:

7. Why do we not ever run patient tieins around the outer litter rail?

8. In the space below, sketch how you would set up a brute force hauling system. Pretend that the paper is a hillside and draw in some trees for anchors. Label appropriately.

NOTES - (1) ORIGINAL MAPS WILL BE AVAILABLE AT THE PRACTICAL TEST; YOU ARE FREE TO CONSULT YOUR OWN ORIGINAL QUAD IF YOU HAVE ONE.

(2) NO TIME LIMIT

(3) YOU MAY USE A PROTRACTOR + RULER

(4) FEEL FREE TO QUALIFY YOUR ANSWERS WITH WRITE-IN COMMENTS.

ON MY HONOR, I HAVE NEITHER GIVEN NOR RECEIVED AID ON THIS EXAM.

(SIGN)

Gravel Pit
BM 968
Edinburg Gap
Run
POWELL MOUNTAIN
Peters Mill
TRAIL
Waonaze Peak
Edinburg Gap
GEORGE WASHINGTON
NATIONAL FOREST
Spring
BM 1360
Mullins Rock
TRAIL
MAP: CHARLIE
DECL.: 6½° W
0 1 2 3 4

FIGURE 1

UNITED STATES
DEPARTMENT OF THE INTERIOR
GEOLOGICAL SURVEY

COMMONWEALTH OF VIRGINIA
DIVISION OF MINERAL RESOURCES
JAMES L. CALVER, STATE GEOLOGIST

ELKTON EAST QUADRANGLE
VIRGINIA
7.5 MINUTE SERIES (TOPOGRAPHIC)

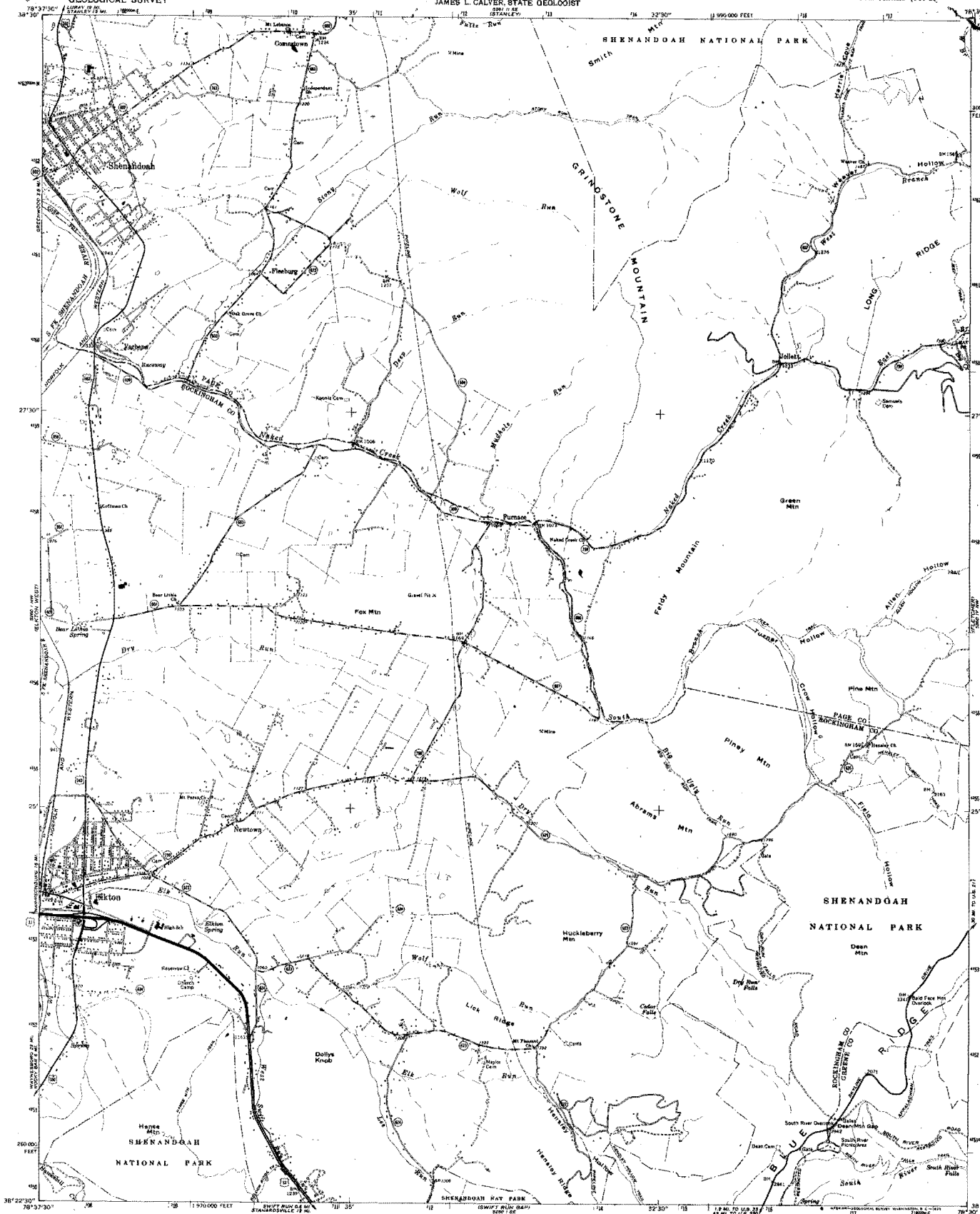

Mapped, edited, and published by the Geological Survey

Control by USGS and USC&GS

Topography by photogrammetric methods from aerial photographs taken 1963. Field checked 1965

Polyconic projection. 1927 North American datum
10,000-foot grid based on Virginia coordinate system, north zone
1000-meter Universal Transverse Mercator grid ticks, zone 17, shown in blue

Fine red dashed lines indicate selected fence and field lines where generally visible on aerial photographs. This information is unchecked

Revisions shown in purple compiled in cooperation with Commonwealth of Virginia agencies from aerial photographs taken 1972. This information not field checked

UTM GRID AND 1972 MAGNETIC NORTH DECLINATION AT CENTER OF SHEET

SCALE 1:24 000

CONTOUR INTERVAL 40 FEET
DOTTED LINES REPRESENT 20-FOOT CONTOURS
DATUM IS MEAN SEA LEVEL

THIS MAP COMPLIES WITH NATIONAL MAP ACCURACY STANDARDS
FOR SALE BY U. S. GEOLOGICAL SURVEY, WASHINGTON, D. C. 20242
AND VIRGINIA DIVISION OF MINERAL RESOURCES, CHARLOTTESVILLE, VIRGINIA 22903
A FOLDER DESCRIBING TOPOGRAPHIC MAPS AND SYMBOLS IS AVAILABLE ON REQUEST

QUADRANGLE LOCATION

ROAD CLASSIFICATION

Heavy-duty — Light-duty
Medium-duty — Unimproved dirt
U.S. Route — State Route

ELKTON EAST, VA.

N3822.5—W7830/7.5

1965
PHOTOREVISED 1972
AMS 5380 I NE—SERIES V834

FIGURE 2

PLEASE ALSO
ADD P. 44 OF
MODULE II AS
THE 3RD MAP ~~FR~~
FOR THIS TEST.

THANKS.